The Sojourn family went on a vacation. They started with $2000. If they spent $150 each day, write which expression represents how much money they had after *x* days.

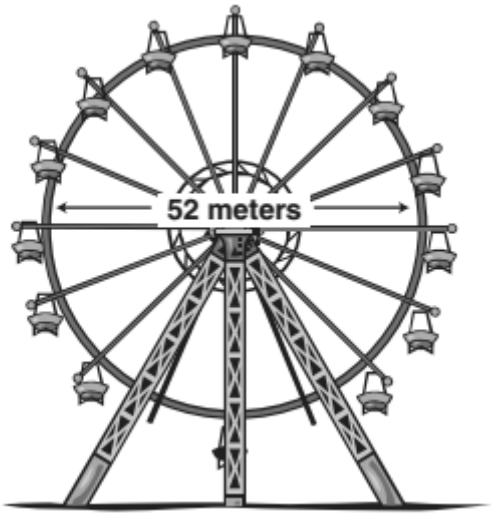

A Ferris wheel at the local fair has a diameter of 52 metres. Write the expression which can be used to find its circumference (C) in meters?

Which figure is an acute triangle?

A.

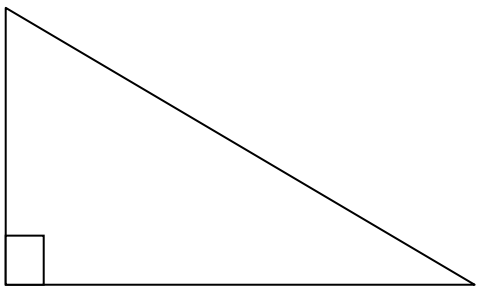

B.

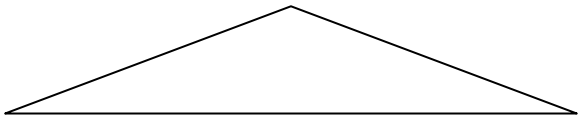

C.

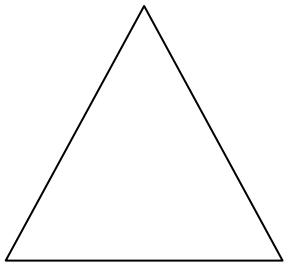

D.

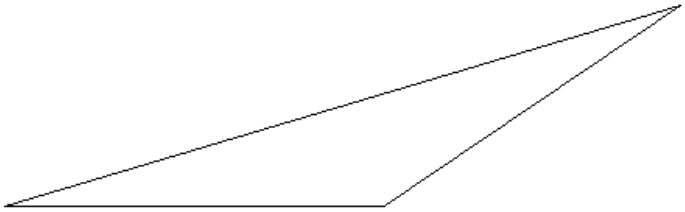